Party Time

Tim's party started at 4 o'clock but some of his friends got stuck in a traffic jam. Fill in the chart to show when they arrived and how late they were. Draw what time they arrived on the clocks.

name	Time of arrival	Number of minutes late
Sari	5 past 4	
Callum		30 minutes
Tom	Quarter past 4	
Wendy		10 minutes
Jackson		20 minutes
Hasan	25 past 4	

Golden Time

© Open2learn Ltd 2009. All Rights Reserved. www.golden-time.co.uk

Party Time

Sari

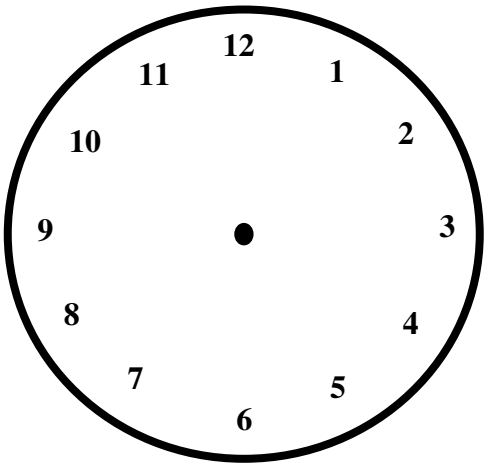

Callum

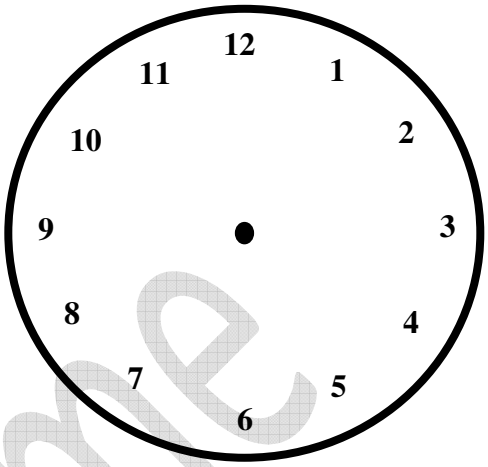

Tom

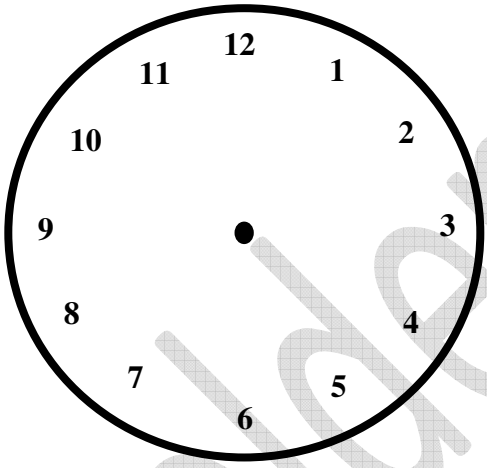

Wendy

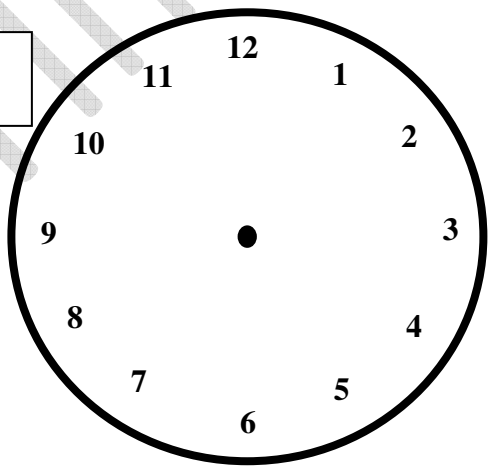

Jackson

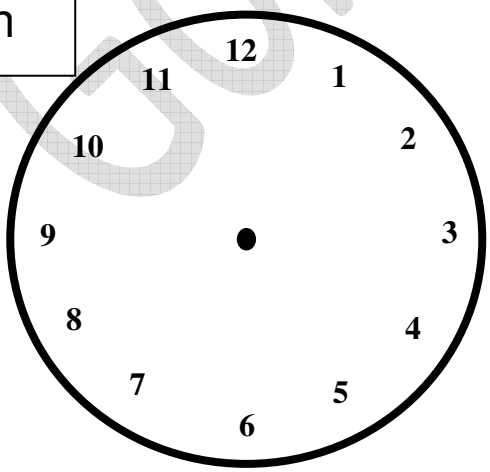

Hasan

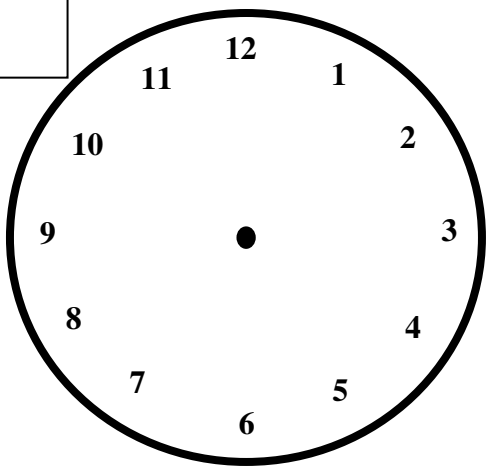

Golden Time

© Open2learn Ltd 2009. All Rights Reserved. www.golden-time.co.uk